Complimentary Copy—Not For Sale

OXFORD

New Syllabus

PRIMARY MATHEMATICS

Activity Handbook

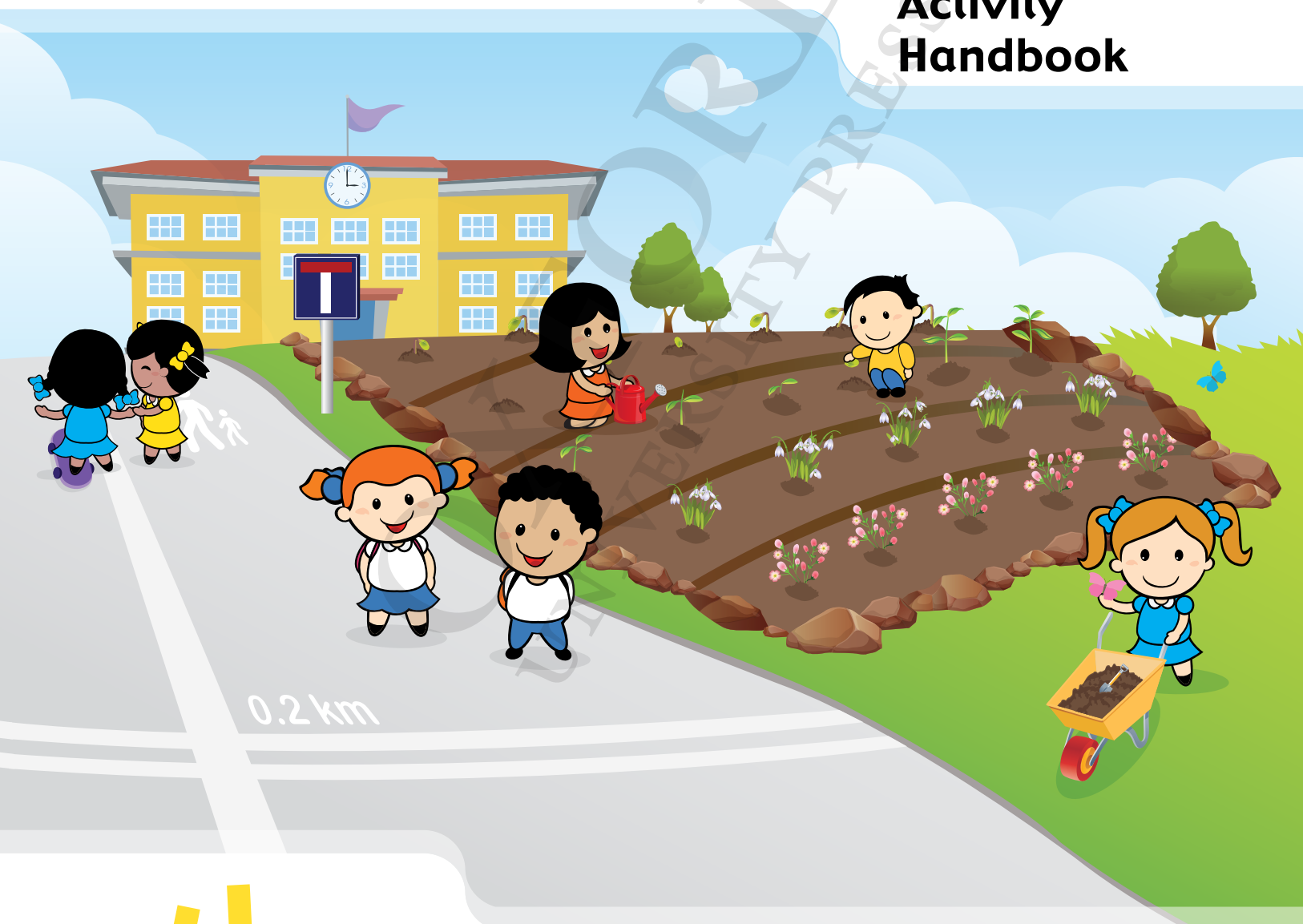

4

Consultant and Author: **Shazia Asad**

OXFORD
UNIVERSITY PRESS

Place-Value Chart

Ten Thousands	Thousands	Hundreds	Tens	Ones

Ten Thousands	Thousands	Hundreds	Tens	Ones

Ten Thousands	Thousands	Hundreds	Tens	Ones

Ten Thousands	Thousands	Hundreds	Tens	Ones

Ten Thousands	Thousands	Hundreds	Tens	Ones

Ten Thousands	Thousands	Hundreds	Tens	Ones

Ten Thousands	Thousands	Hundreds	Tens	Ones

OXFORD UNIVERSITY PRESS

Place-Value Cards (Ones, Tens and Hundreds)

0 1 2 3 4

5 6 7 8 9

00 10 20 30 40

50 60 70 80 90

000 100 200

300 400 500

600 700 800

900

OXFORD UNIVERSITY PRESS

Place-Value Cards (Thousands)

0 0 0 0	1 0 0 0
2 0 0 0	3 0 0 0
4 0 0 0	5 0 0 0
6 0 0 0	7 0 0 0
8 0 0 0	9 0 0 0

OXFORD UNIVERSITY PRESS

Place-Value Cards (Ten Thousands)

0 0 0 0 0	1 0 0 0 0
2 0 0 0 0	3 0 0 0 0
4 0 0 0 0	5 0 0 0 0
6 0 0 0 0	7 0 0 0 0
8 0 0 0 0	9 0 0 0 0

OXFORD UNIVERSITY PRESS

Number Discs

1000

100

10000

10

1

OXFORD UNIVERSITY PRESS

NSPM 4 Chapter 1 Lessons 1 – 3, Chapter 8 Lessons 1 – 4, Chapter 9 Lessons 1 – 4

Blank Cards

OXFORD UNIVERSITY PRESS

Number Pattern Cards

4350	4450	?	?	4750	4850	4950	?

9460	8460	?	6460	5460	4460	?	?

OXFORD UNIVERSITY PRESS

Roman Numeral Cards

I	II	III
V	X	L
	C	

OXFORD UNIVERSITY PRESS

* Note to teacher:

- Cut out and laminate the cards. Use them during class discussions to help pupils recognise roman numerals.

Hundred Chart

1	2	3	4	5	6	7	8	9	10
11	12	13	14	15	16	17	18	19	20
21	22	23	24	25	26	27	28	29	30
31	32	33	34	35	36	37	38	39	40
41	42	43	44	45	46	47	48	49	50
51	52	53	54	55	56	57	58	59	60
61	62	63	64	65	66	67	68	69	70
71	72	73	74	75	76	77	78	79	80
81	82	83	84	85	86	87	88	89	90
91	92	93	94	95	96	97	98	99	100

OXFORD UNIVERSITY PRESS

Play Money

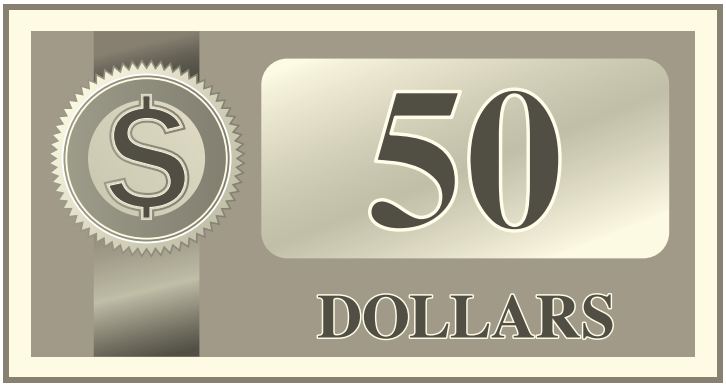

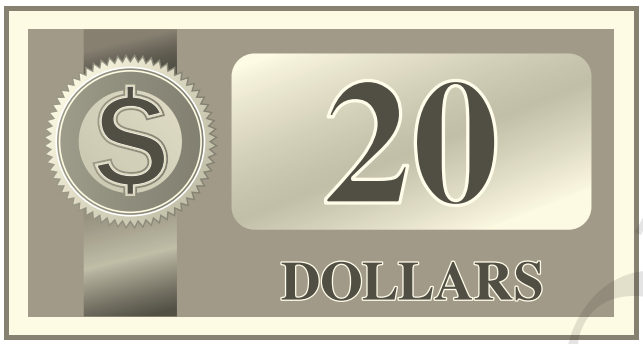

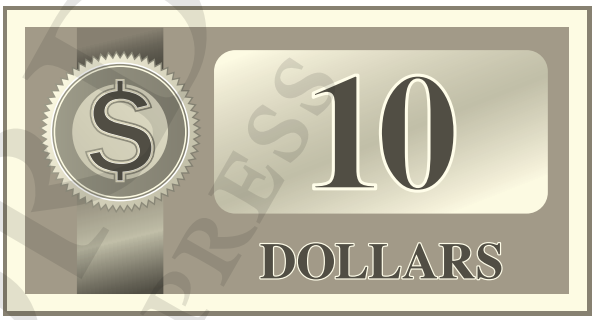

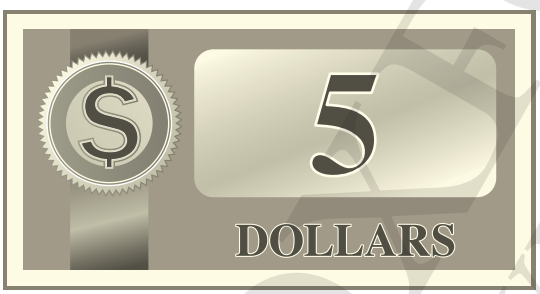

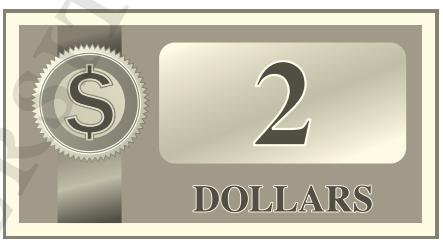

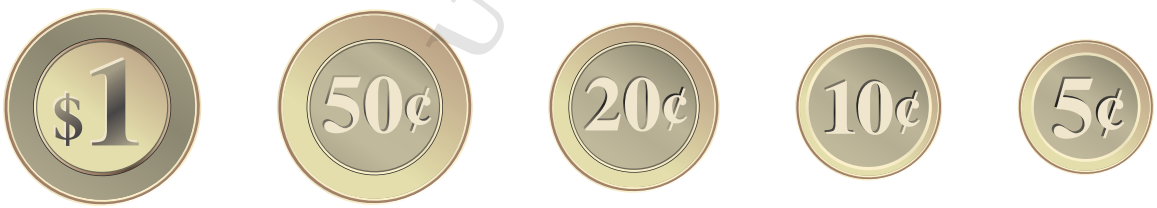

OXFORD UNIVERSITY PRESS

Division Algorithm Template

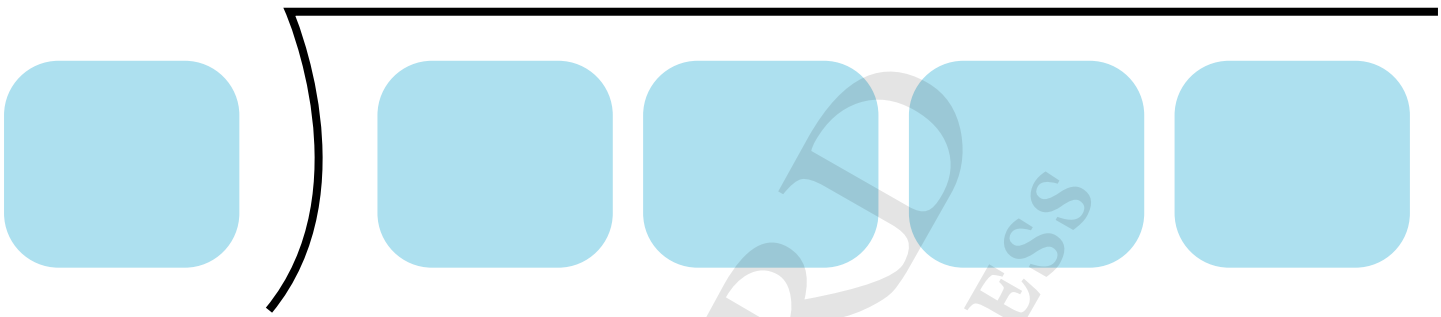

OXFORD UNIVERSITY PRESS

* Note to teacher:

- Laminate the template and use markers to do divisions.

4-Step Approach to Problem Solving Template

Step 1: Understanding the problem

Step 2: Translate key elements into a diagram (model)

Step 3: Examine the model and write the number equation

Step 4: Check the answer

OXFORD UNIVERSITY PRESS

Fraction Discs

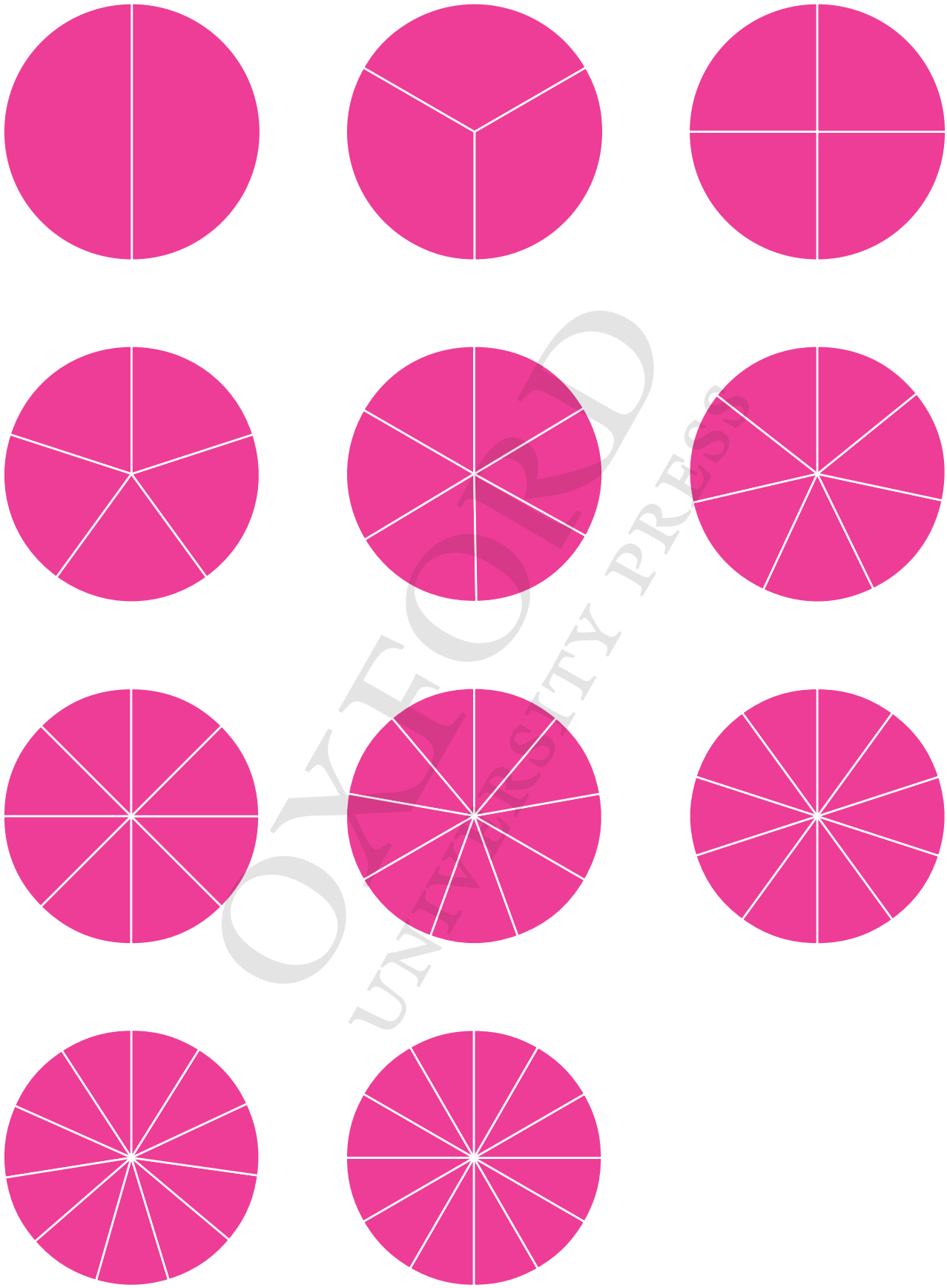

OXFORD UNIVERSITY PRESS

Fraction Bars

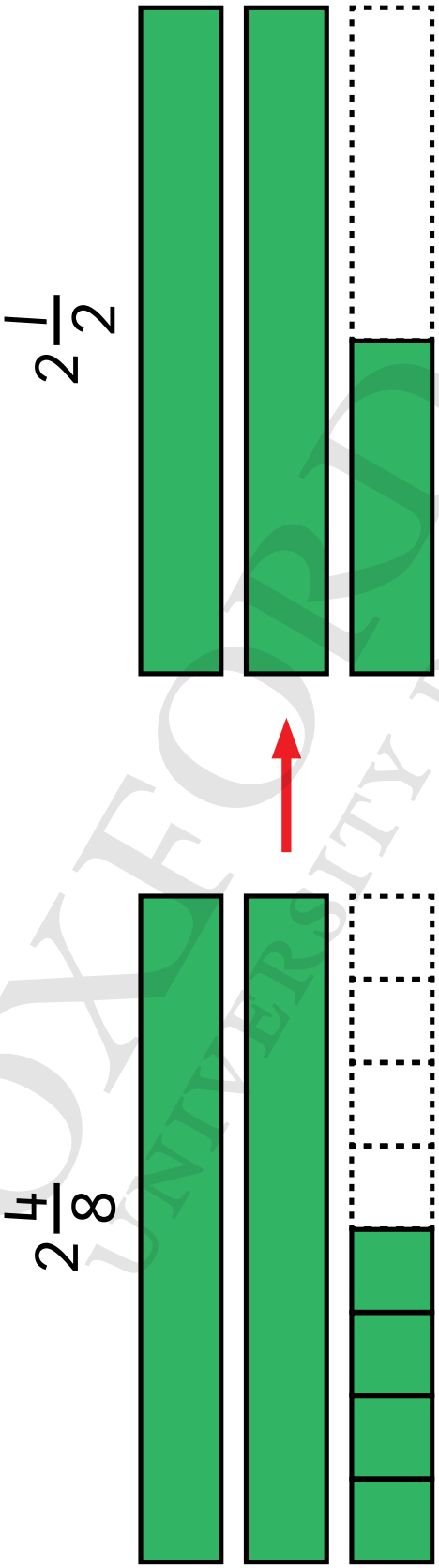

OXFORD UNIVERSITY PRESS

Improper Fraction Cards

$\frac{5}{3}$

$\frac{6}{5}$

$\frac{16}{7}$

$\frac{8}{5}$

OXFORD UNIVERSITY PRESS

Improper Fraction Cards

$\frac{16}{12}$

$\frac{26}{4}$

$\frac{24}{10}$

$\frac{30}{8}$

OXFORD UNIVERSITY PRESS

Improper Fraction Cards

$\frac{11}{3}$

$\frac{47}{8}$

$\frac{14}{5}$

$\frac{9}{2}$

OXFORD UNIVERSITY PRESS

Mixed Number Cards

$3\frac{2}{3}$

$2\frac{4}{5}$

$5\frac{7}{8}$

$4\frac{1}{2}$

OXFORD UNIVERSITY PRESS

Fraction Cards

$\frac{1}{2}$	$\frac{1}{3}$	$\frac{2}{3}$	$\frac{1}{4}$
$\frac{2}{4}$	$\frac{3}{4}$	$\frac{1}{5}$	$\frac{2}{5}$
$\frac{3}{5}$	$\frac{4}{5}$	$\frac{1}{6}$	$\frac{2}{6}$

OXFORD UNIVERSITY PRESS

Fraction Cards

$\frac{3}{6}$	$\frac{4}{6}$	$\frac{5}{6}$	$\frac{1}{7}$
$\frac{2}{7}$	$\frac{3}{7}$	$\frac{4}{7}$	$\frac{5}{7}$
$\frac{6}{7}$	$\frac{1}{8}$	$\frac{2}{8}$	$\frac{3}{8}$

OXFORD UNIVERSITY PRESS

Fraction Cards

$\frac{4}{8}$	$\frac{5}{8}$	$\frac{6}{8}$	$\frac{7}{8}$
$\frac{1}{9}$	$\frac{2}{9}$	$\frac{3}{9}$	$\frac{4}{9}$
$\frac{5}{9}$	$\frac{6}{9}$	$\frac{7}{9}$	$\frac{8}{9}$

OXFORD UNIVERSITY PRESS

Fraction Cards

$\frac{1}{10}$	$\frac{2}{10}$	$\frac{3}{10}$
$\frac{4}{10}$	$\frac{5}{10}$	$\frac{6}{10}$
$\frac{7}{10}$	$\frac{8}{10}$	$\frac{9}{10}$

OXFORD UNIVERSITY PRESS

Numeral Cards (1 to 9)

0	1
2	3
4	5
6	7
8	9

OXFORD UNIVERSITY PRESS

Square Grid Paper

OXFORD UNIVERSITY PRESS

NSPM 4 Chapter 4 Lesson 1, Chapter 7 Lesson 2, Chapter 10 Lessons 2 – 3

Symmetric Figures on Square Grid

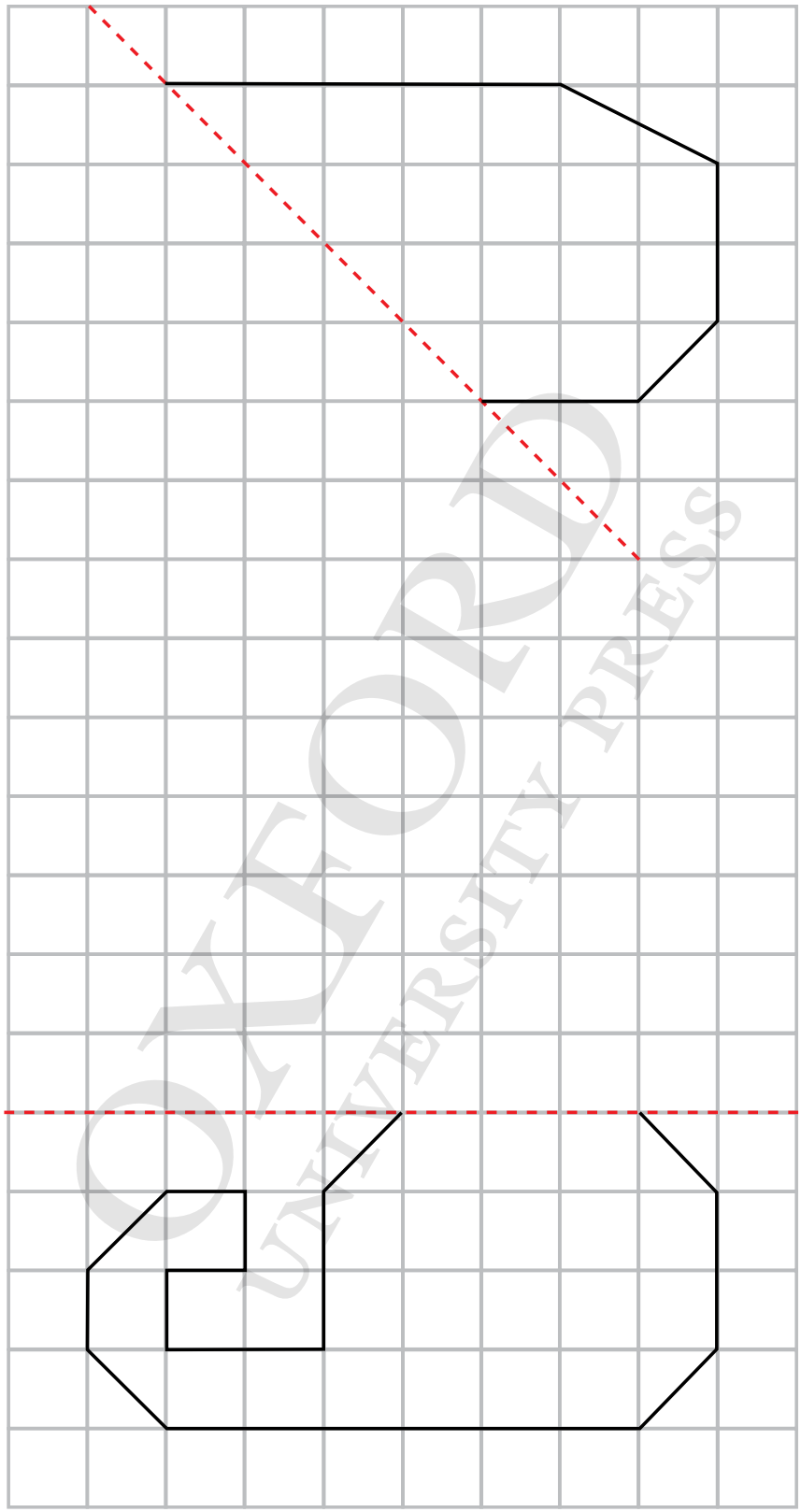

OXFORD UNIVERSITY PRESS

* Note to teacher:

- This is for Question 1 of 'Practice' (Textbook 4 P105).

Symmetric Patterns on Square Grid

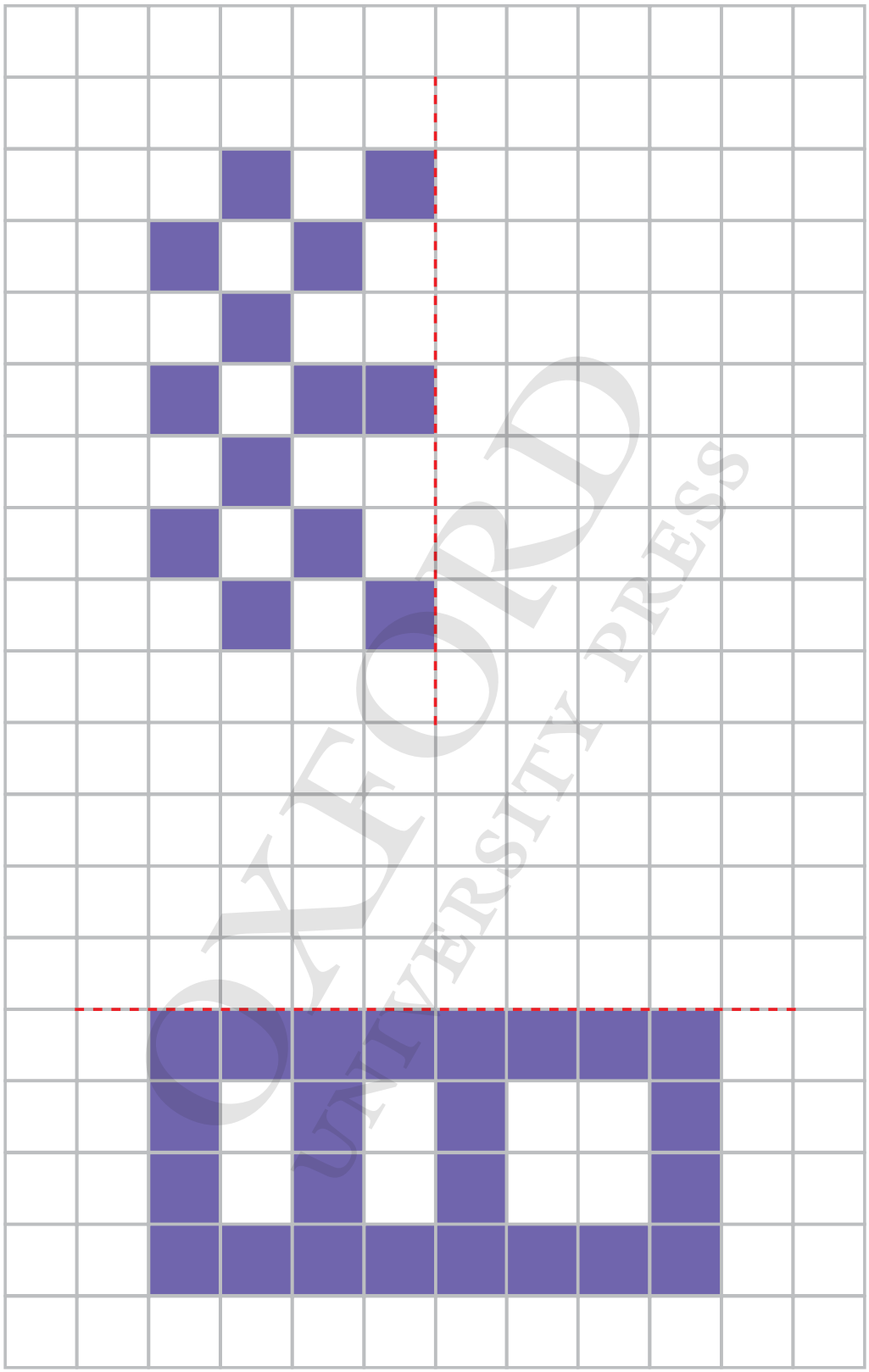

* Note to teacher:

- This is for Question 2 of 'Practice' (Textbook 4 P105).

OXFORD UNIVERSITY PRESS

Diagrams of Angles

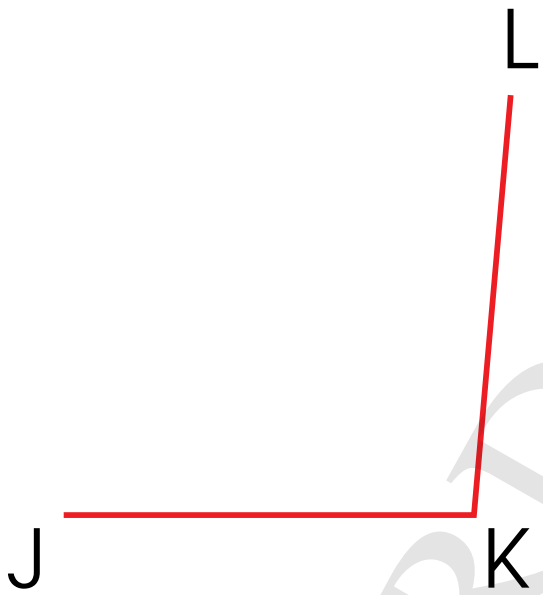

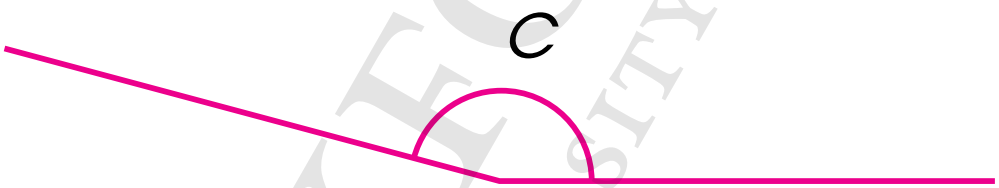

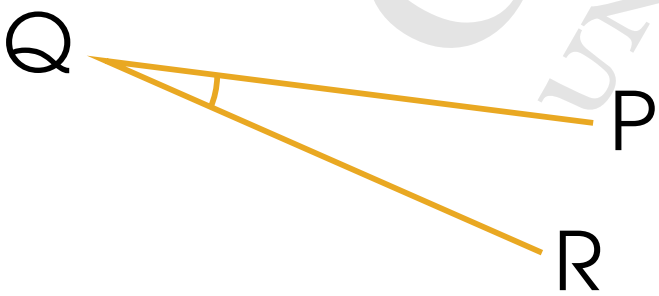

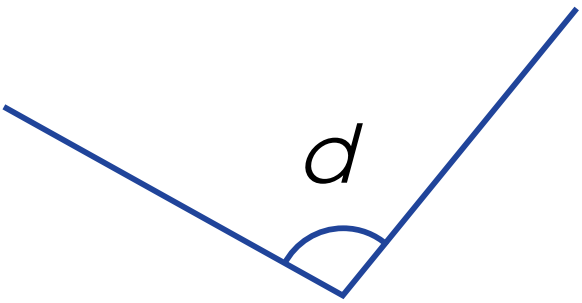

OXFORD UNIVERSITY PRESS

* Note to teacher:

- This is for 'Activity Time' (Textbook 4 P27).

8-Point Compass

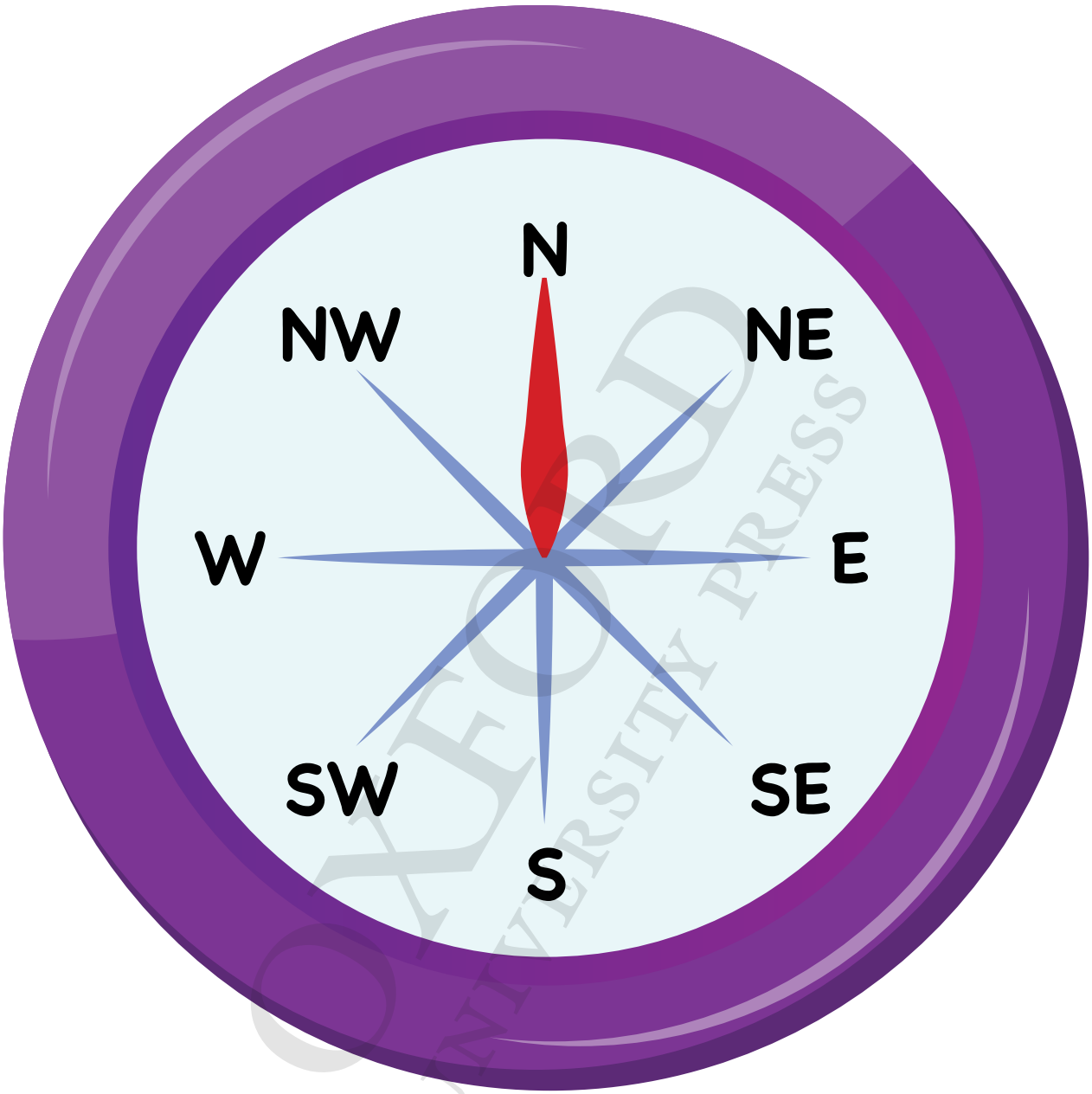

OXFORD UNIVERSITY PRESS

* Note to teacher:

- Cut out and laminate the compass.

Translation of Counter and Shape on Square Grid

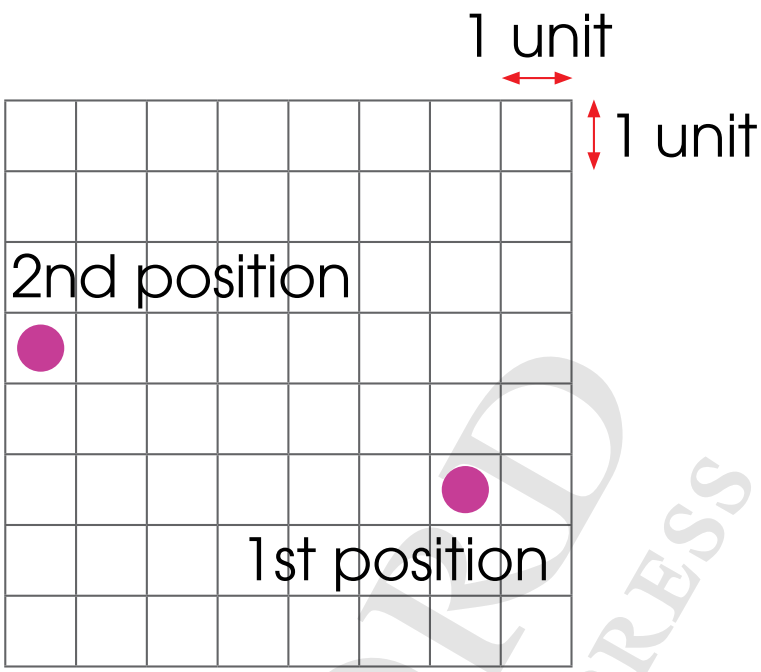

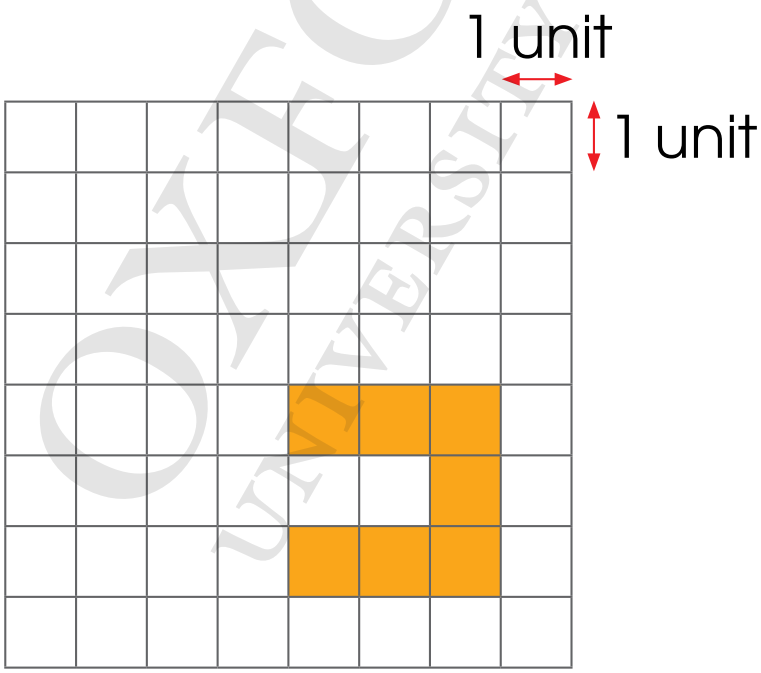

OXFORD UNIVERSITY PRESS

* *Note to teacher:*

- *Cut out and laminate the diagrams.*

Shapes for Tessellations

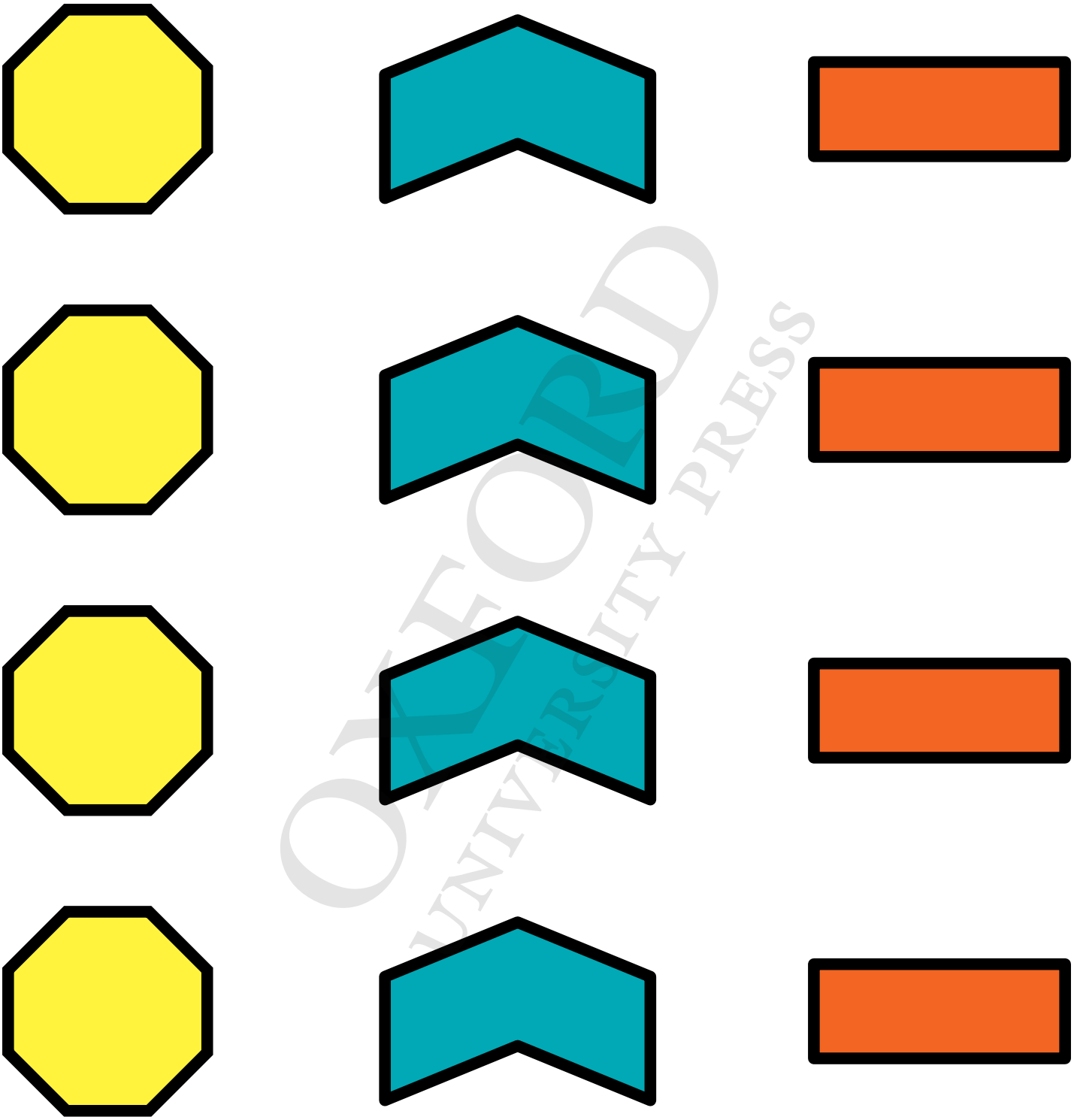

OXFORD UNIVERSITY PRESS

* Note to teacher:

- Cut out and laminate. Make multiple copies.

Shapes for Tessellations

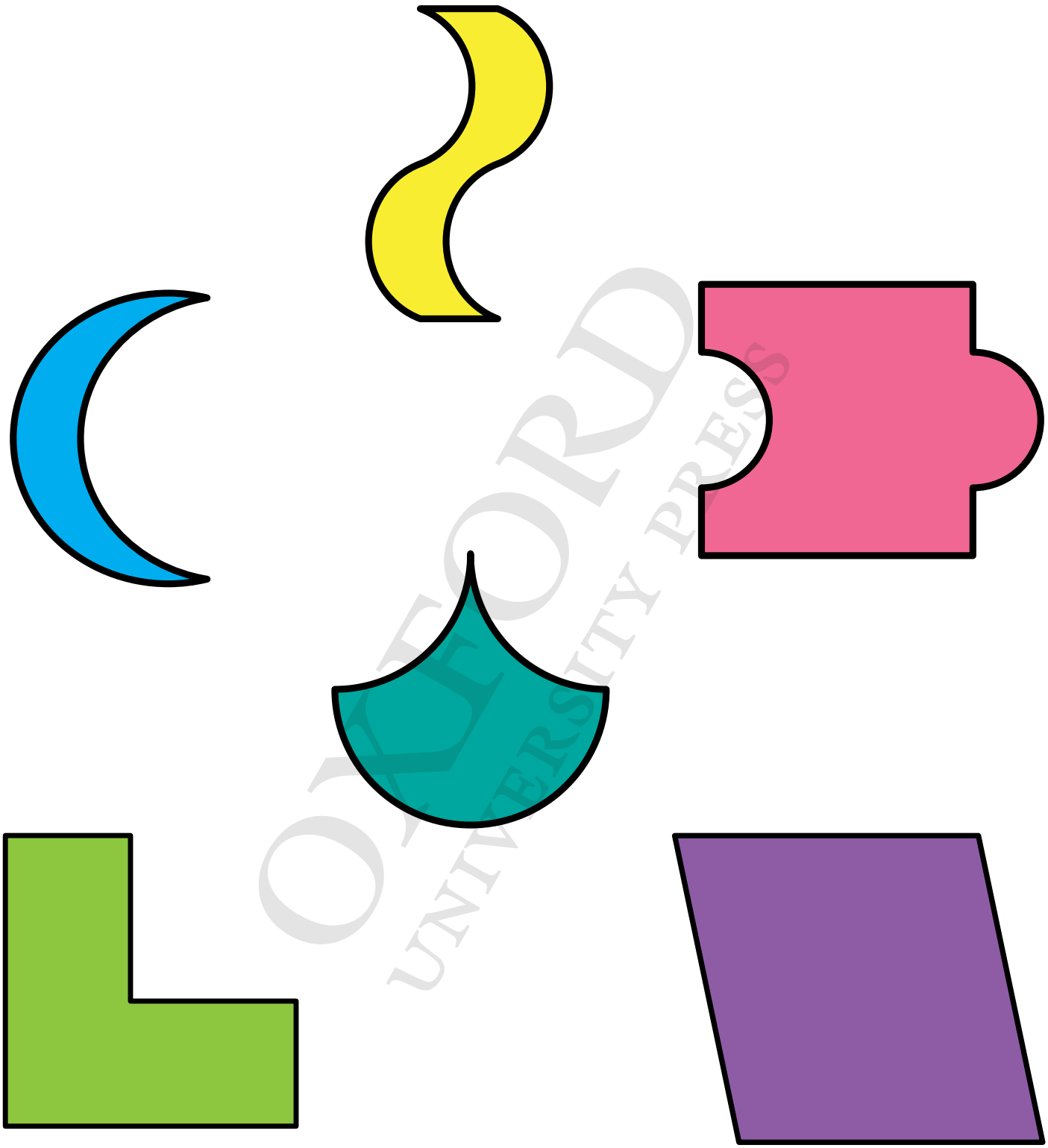

OXFORD UNIVERSITY PRESS

* Note to teacher:

- Cut out the shapes and make multiple copies. These shapes are for 'Mind Workout' and 'Maths Journal' (Textbook 4 P131).

Shapes

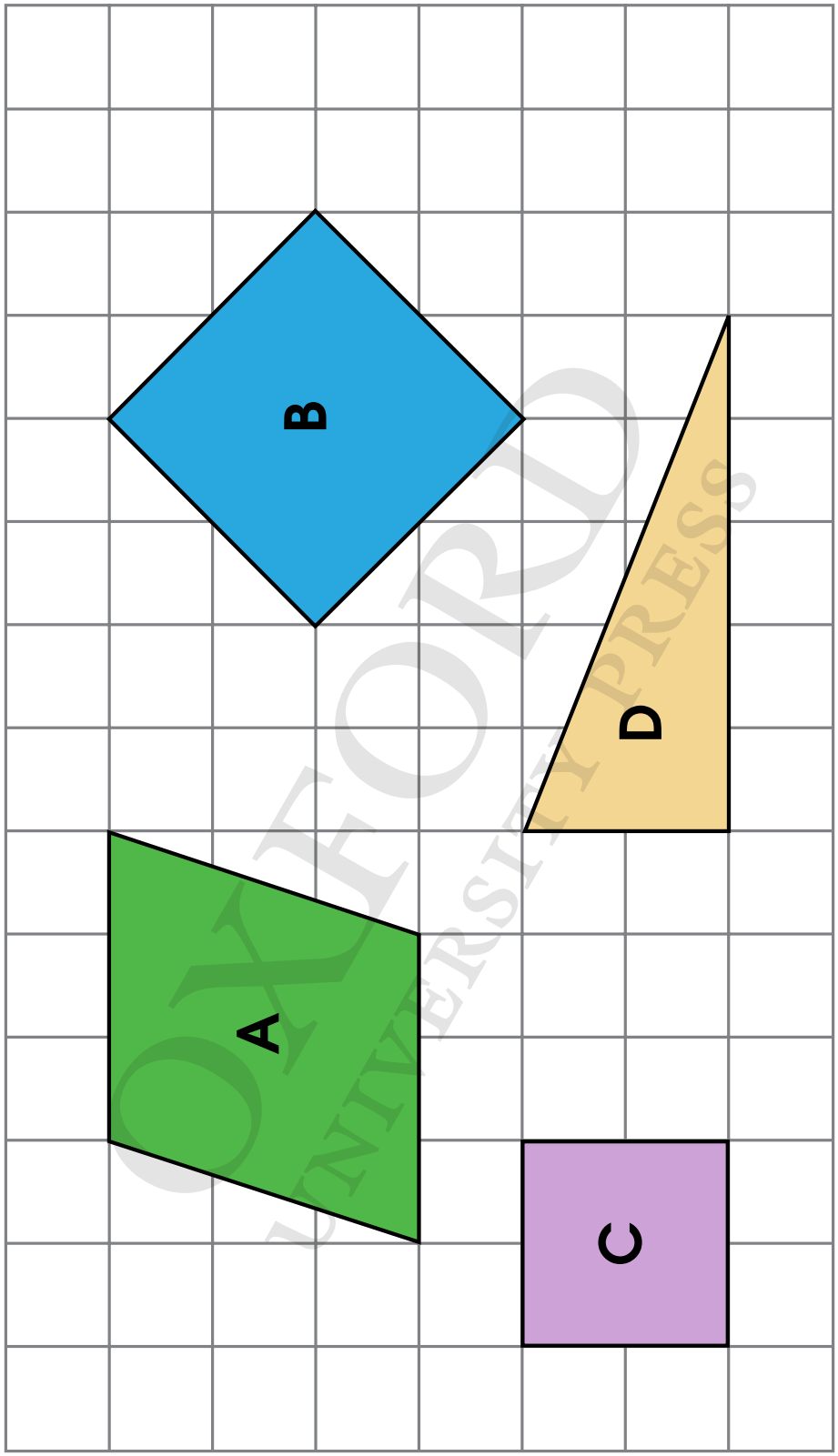

OXFORD UNIVERSITY PRESS

* Note to teacher:

- This is for Question 1 of 'Practice' (Textbook 4 P135).

Shapes

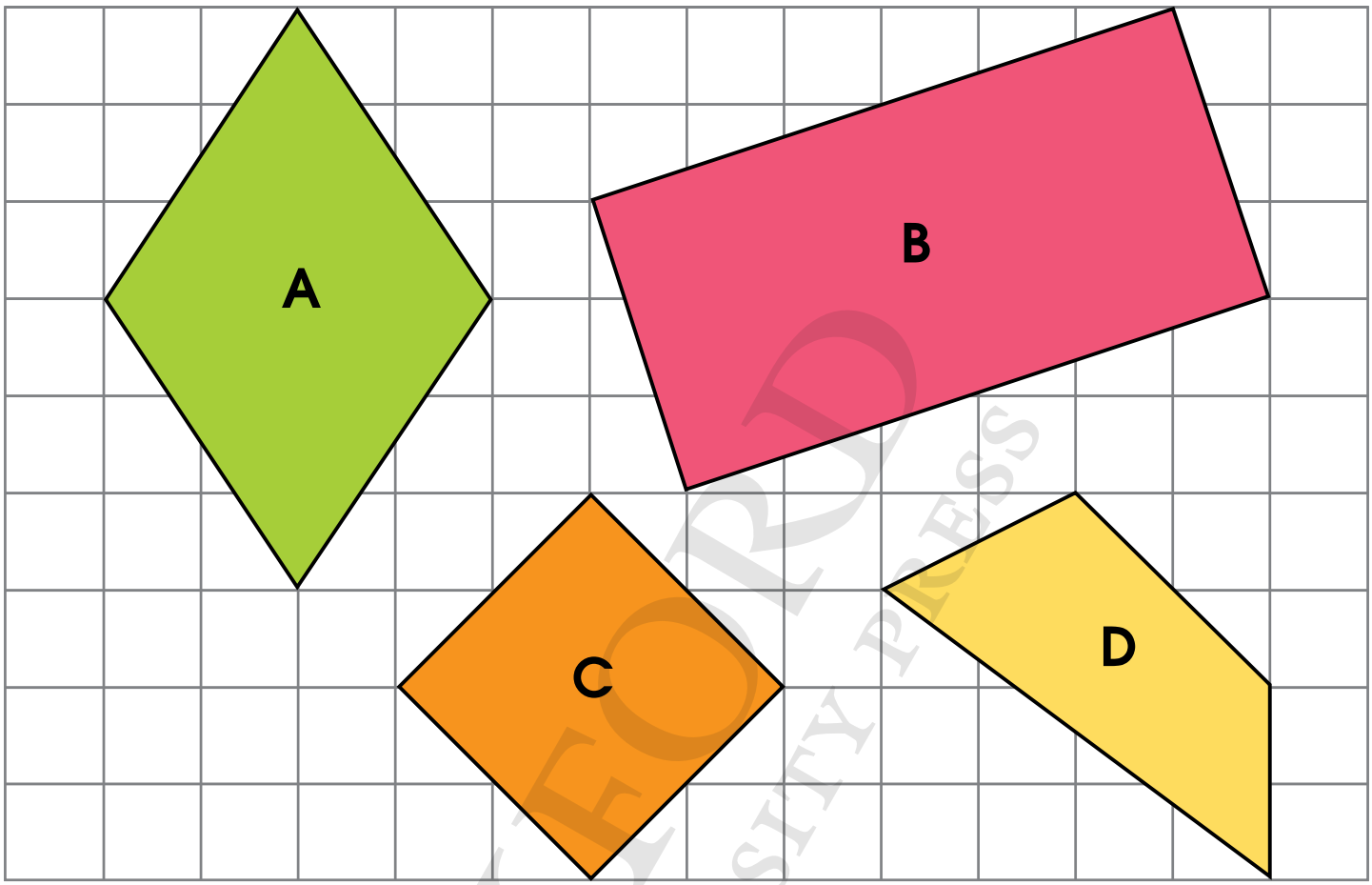

OXFORD UNIVERSITY PRESS

* Note to teacher:

- This is for Question 2 of 'Practice' (Textbook 4 P136).

Play Cards

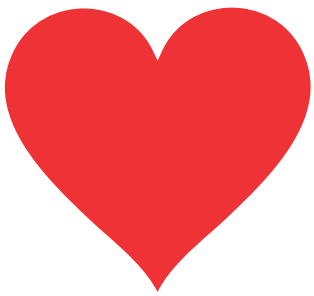

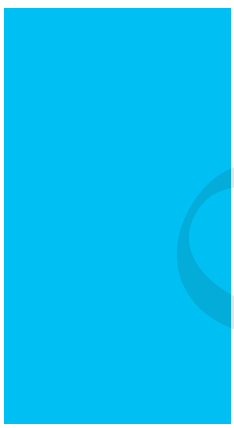

Turn 90° Clockwise

Turn 180° Clockwise

Turn 270° Clockwise

OXFORD UNIVERSITY PRESS

Play Cards

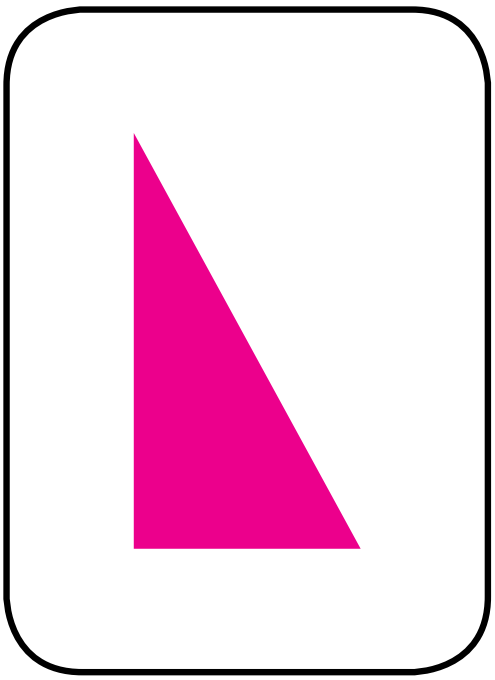

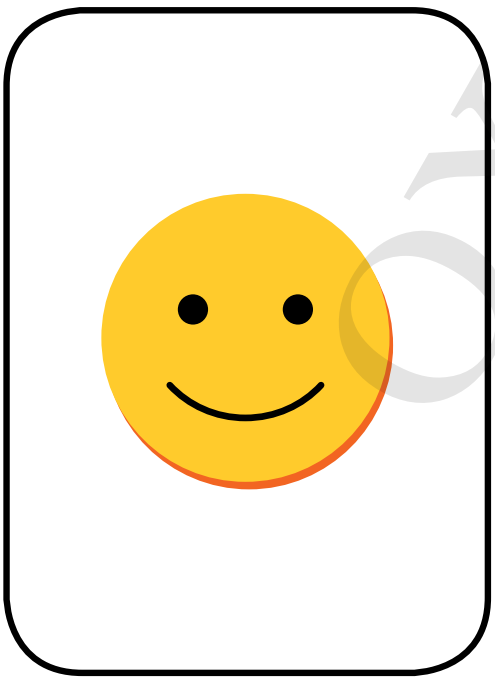

Turn 90° Anticlockwise

Turn 180° Anticlockwise

Turn 360° Anticlockwise

OXFORD UNIVERSITY PRESS

Decimal Bars

OXFORD UNIVERSITY PRESS

Decimal Discs

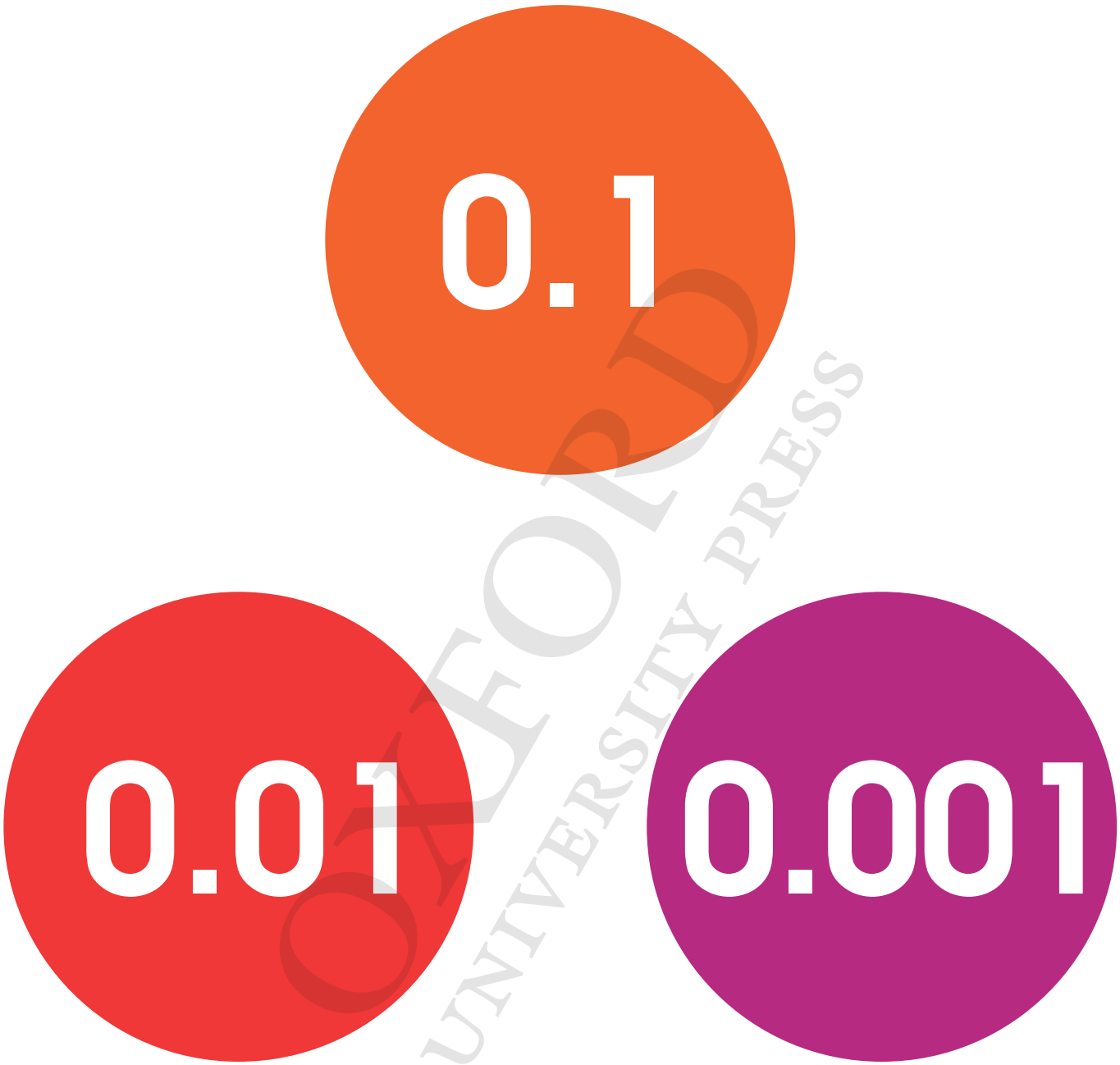

OXFORD UNIVERSITY PRESS

Place-Value Charts

Ones	Tenths

Tens	Ones	Tenths

Ones	Tenths	Hundredths

Tens	Ones	Tenths	Hundredths

Ones	Tenths	Hundredths	Thousandths

Tens	Ones	Tenths	Hundredths	Thousandths

OXFORD UNIVERSITY PRESS

Decimal Bars (1 whole, 1 tenth, 1 hundredth)

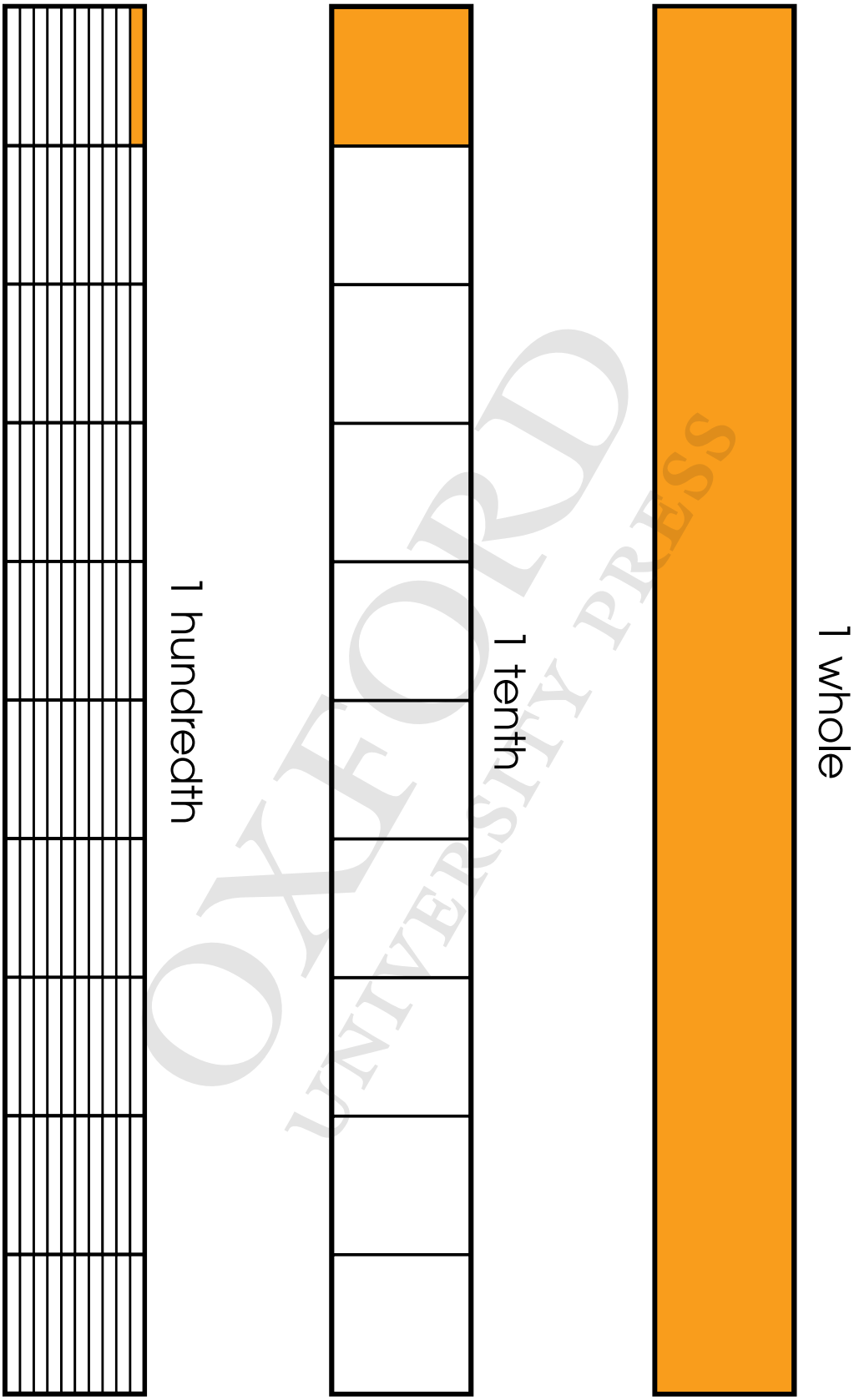

OXFORD UNIVERSITY PRESS

Number Lines

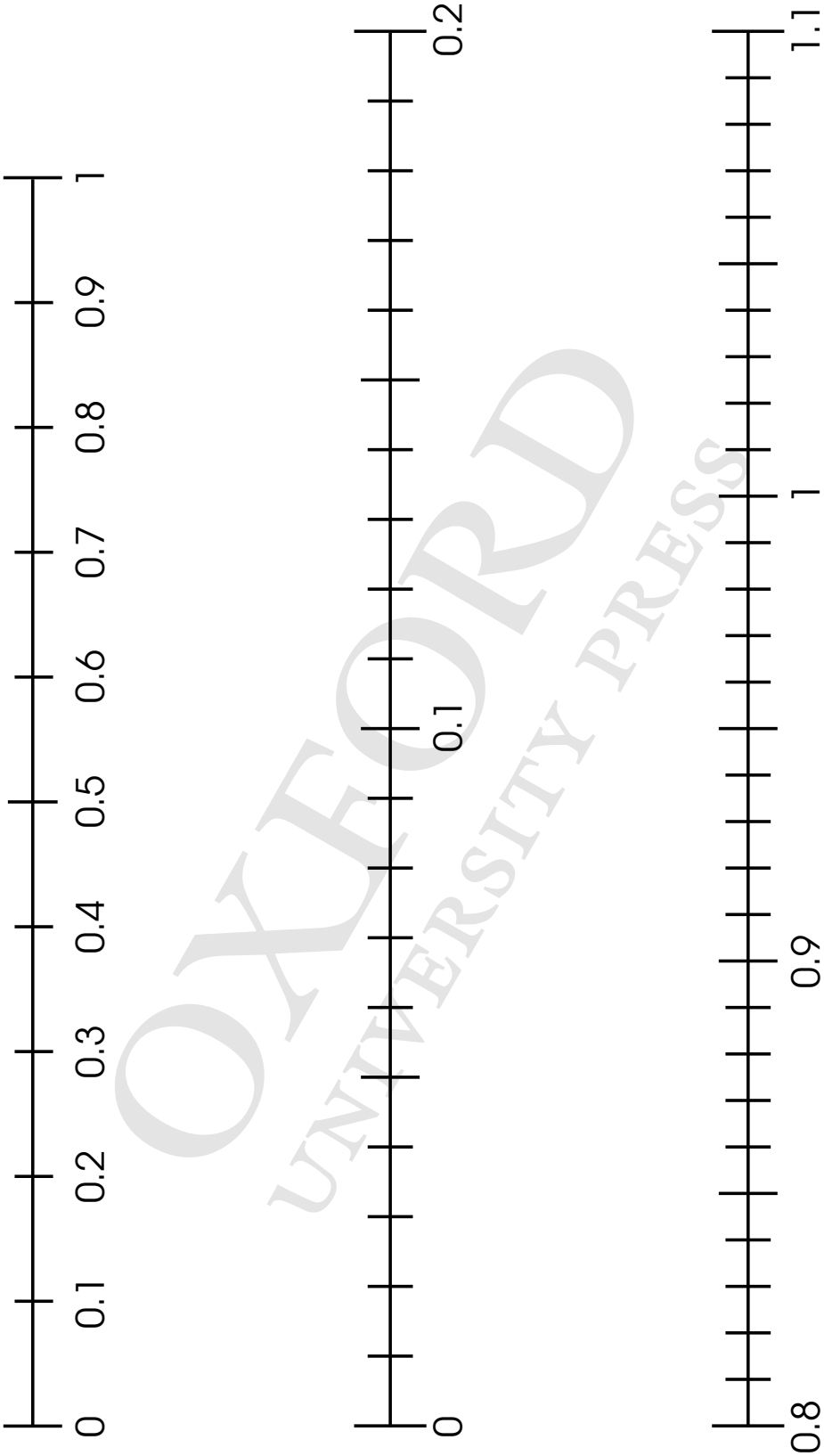

OXFORD UNIVERSITY PRESS

Table of Results

Name	Height as a decimal	Height as a mixed number
Tom	1.34 m	$1\frac{34}{100}$ m

OXFORD UNIVERSITY PRESS

Decimal Bars (1 whole, 1 tenth, 1 hundredth, 1 thousandth)

1 whole

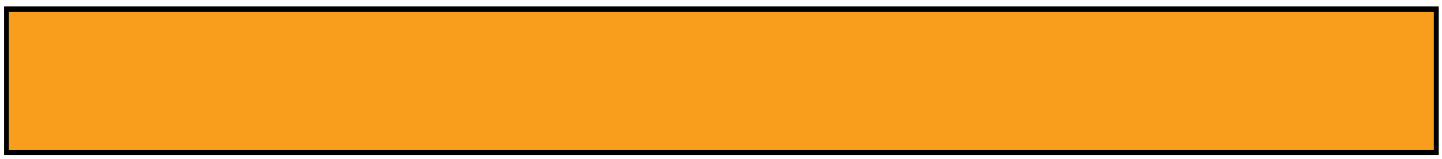

1 tenth

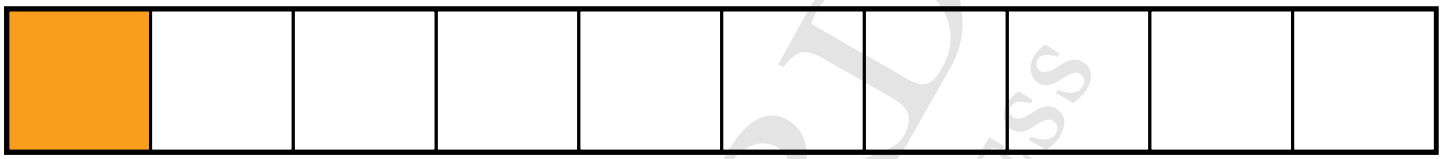

1 hundredth

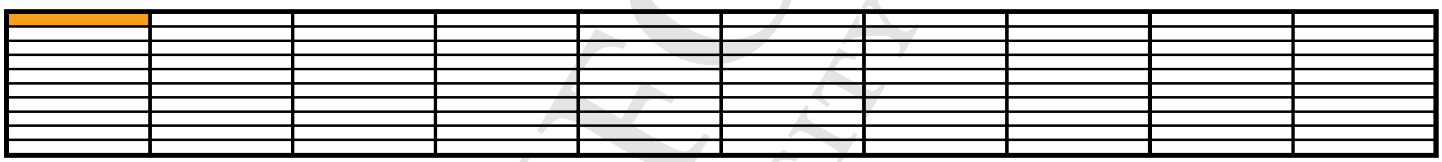

1 thousandth

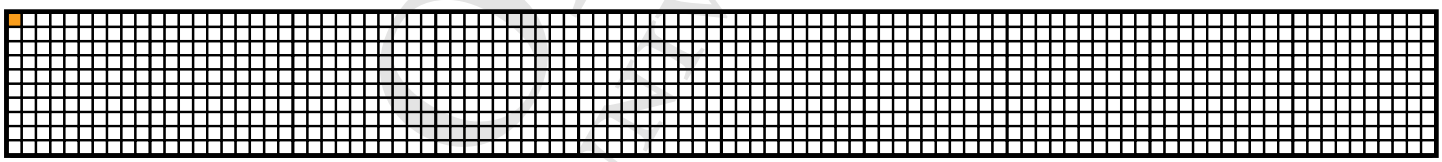

OXFORD UNIVERSITY PRESS

Number Lines

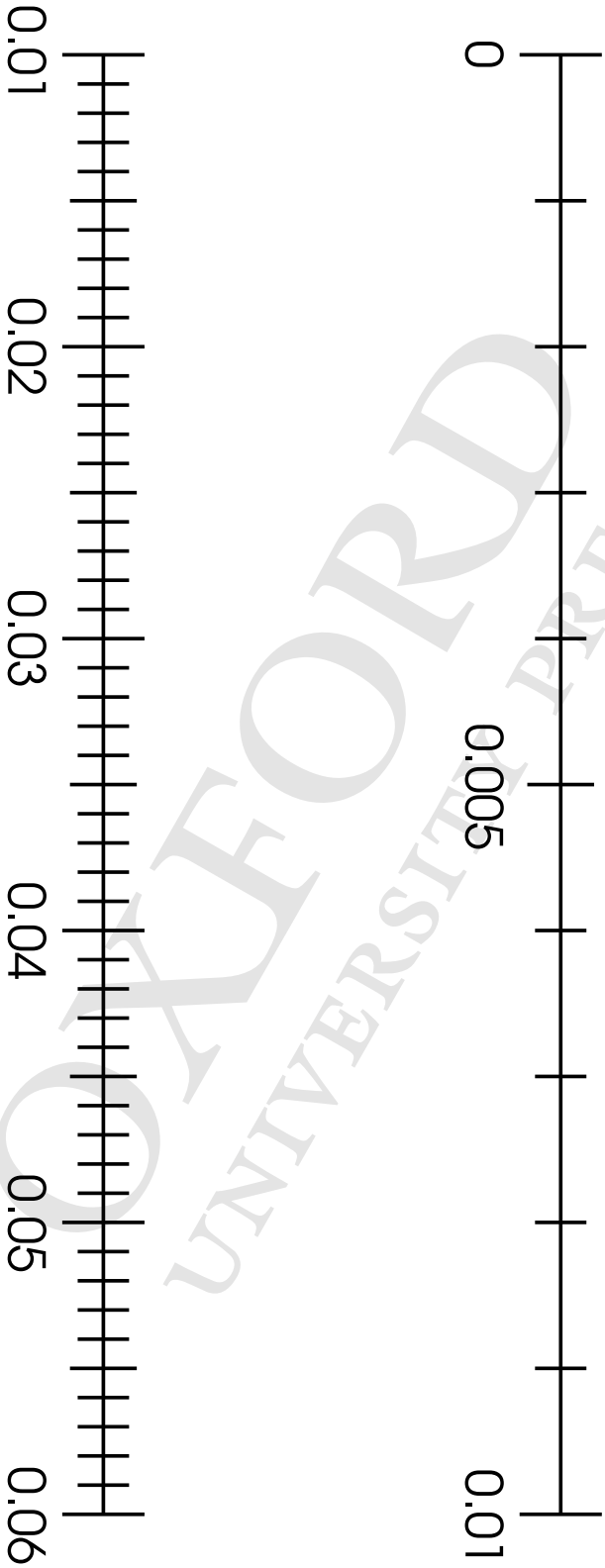

OXFORD UNIVERSITY PRESS

Numeral Cards (0 to 9)

0	1
2	3
4	5
6	7
8	9

OXFORD UNIVERSITY PRESS

Conversion of Fraction Cards

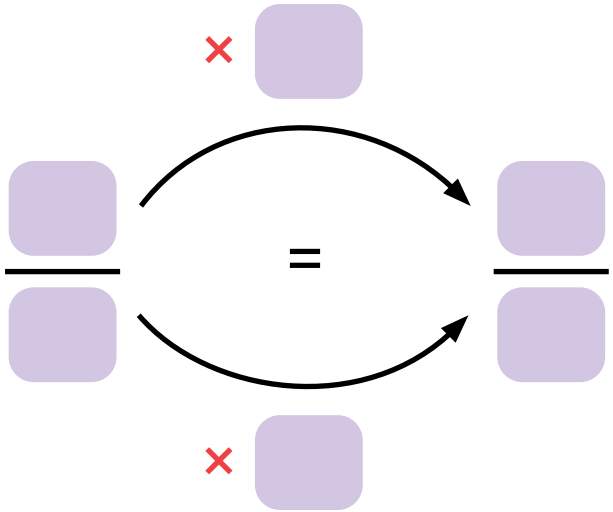

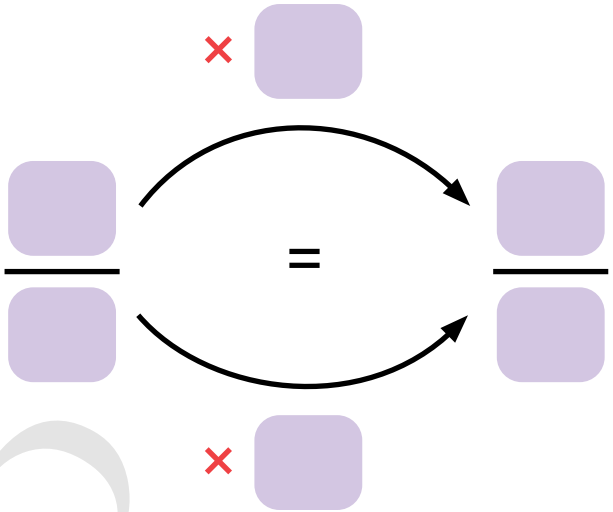

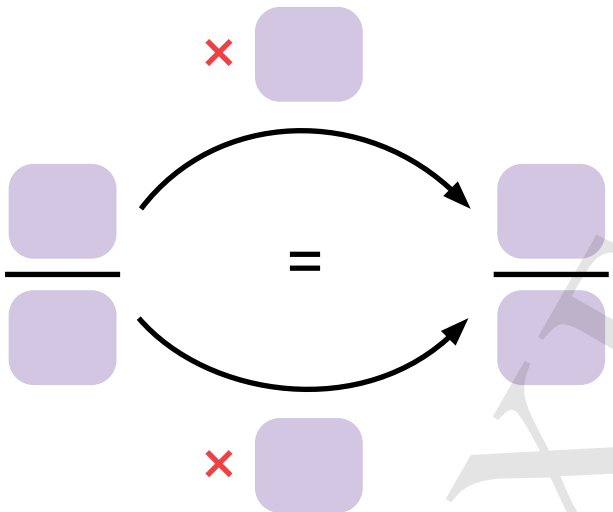

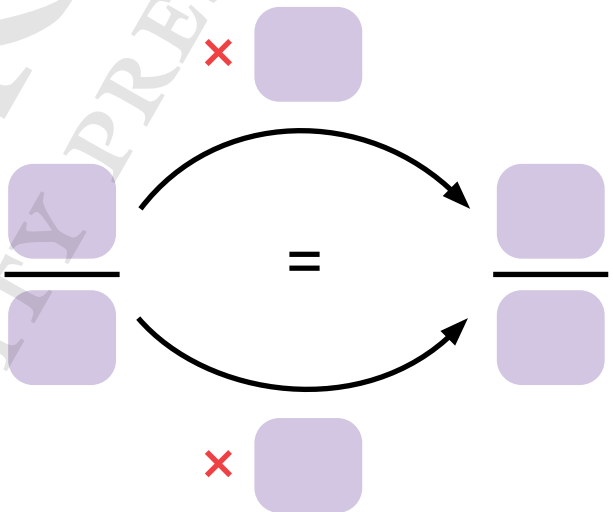

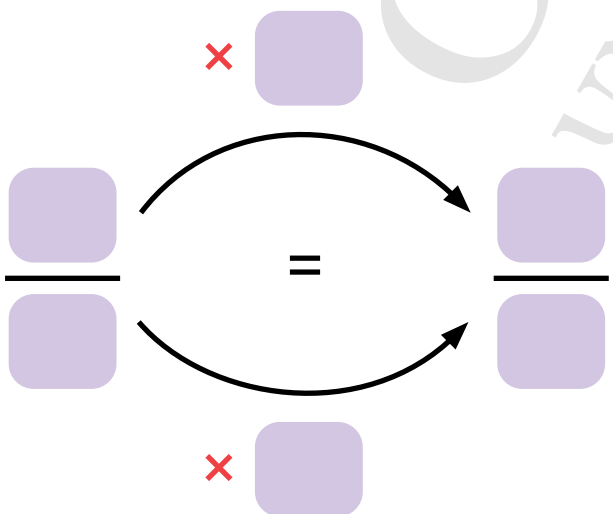

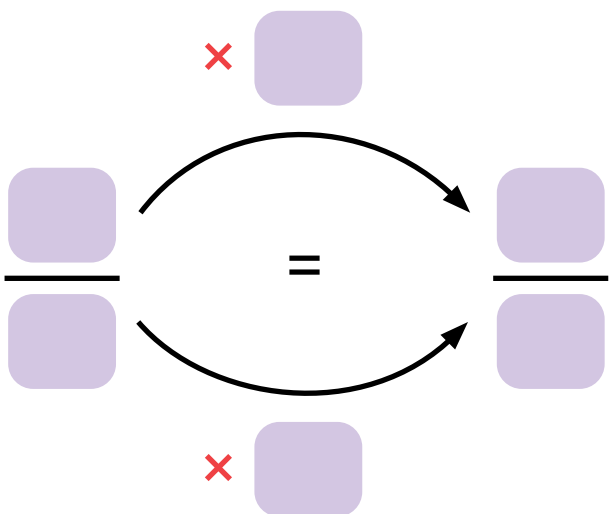

OXFORD UNIVERSITY PRESS

Decimal Cards

0.8	0.6
0.80	0.06
0.800	0.006

OXFORD UNIVERSITY PRESS

Decimal Addition and Subtraction Cards

$3.56 + 0.9$

$4.35 + 1.42$

$7.48 - 0.5$

$9.13 - 0.96$

OXFORD UNIVERSITY PRESS

* Note to teacher:

- Use these cards for 'Activity Time' (Textbook 4 P195).

Division Algorithm Cards

$7 \overline{)\ 2}$

$7 \overline{)\ 3}$

$7 \overline{)\ 4}$

$5 \overline{)\ 4}$

OXFORD UNIVERSITY PRESS

* Note to teacher:

- *These are some divisions using the division algorithm for pupils to work on.*

4-Step Approach to Problem Solving Template

Step 1: Understanding the problem

Step 2: Translate key elements into a diagram (model)

Step 3: Examine the model and write the number equation

Step 4: Check the answer

OXFORD UNIVERSITY PRESS

Rectangles

24 cm

Perimeter = 68 cm ?

40 m

Perimeter = 106 m ?

?

Perimeter = 92 cm 20 cm

?

Perimeter = 146 m 28 m

OXFORD UNIVERSITY PRESS

* Note to teacher:

- Cut the shapes out and laminate them to use for Question 2 in 'Practice' (Textbook 4 P221).

Table of Results

Length	Area
	$4\ cm^2$

OXFORD UNIVERSITY PRESS

* *Note to teacher:*

- *Use this table for 'Activity Time' (Textbook 4 P223).*

Squares

?

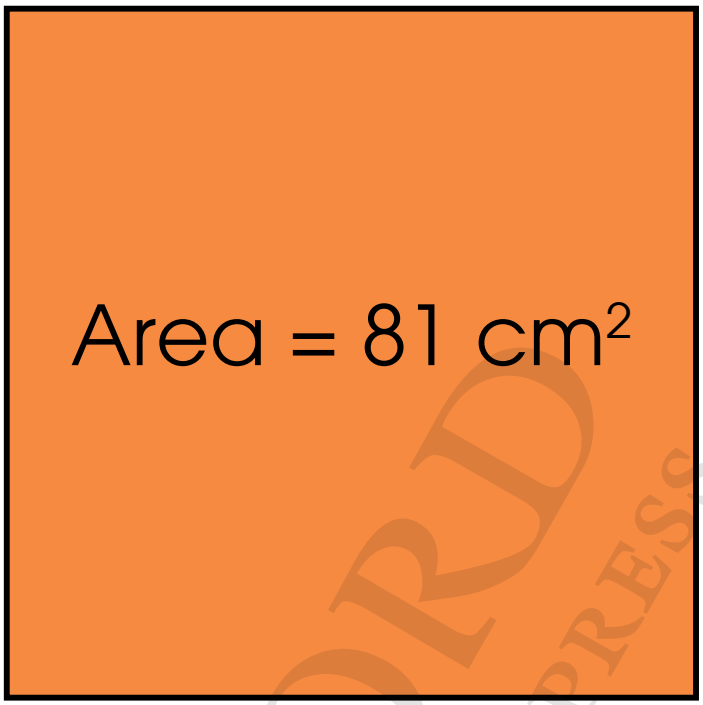

?

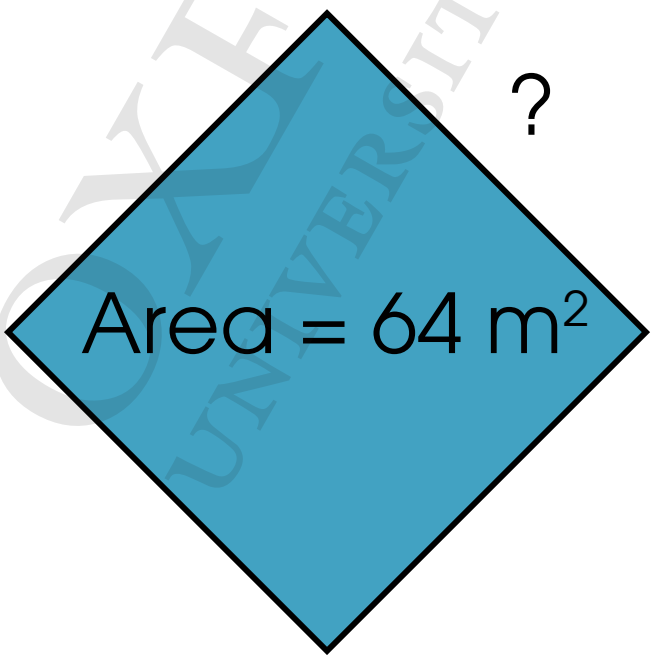

OXFORD UNIVERSITY PRESS

* Note to teacher:

- Cut the shapes out and laminate them to use for Question 1 in 'Practice' (Textbook 4 P224).

Rectangles

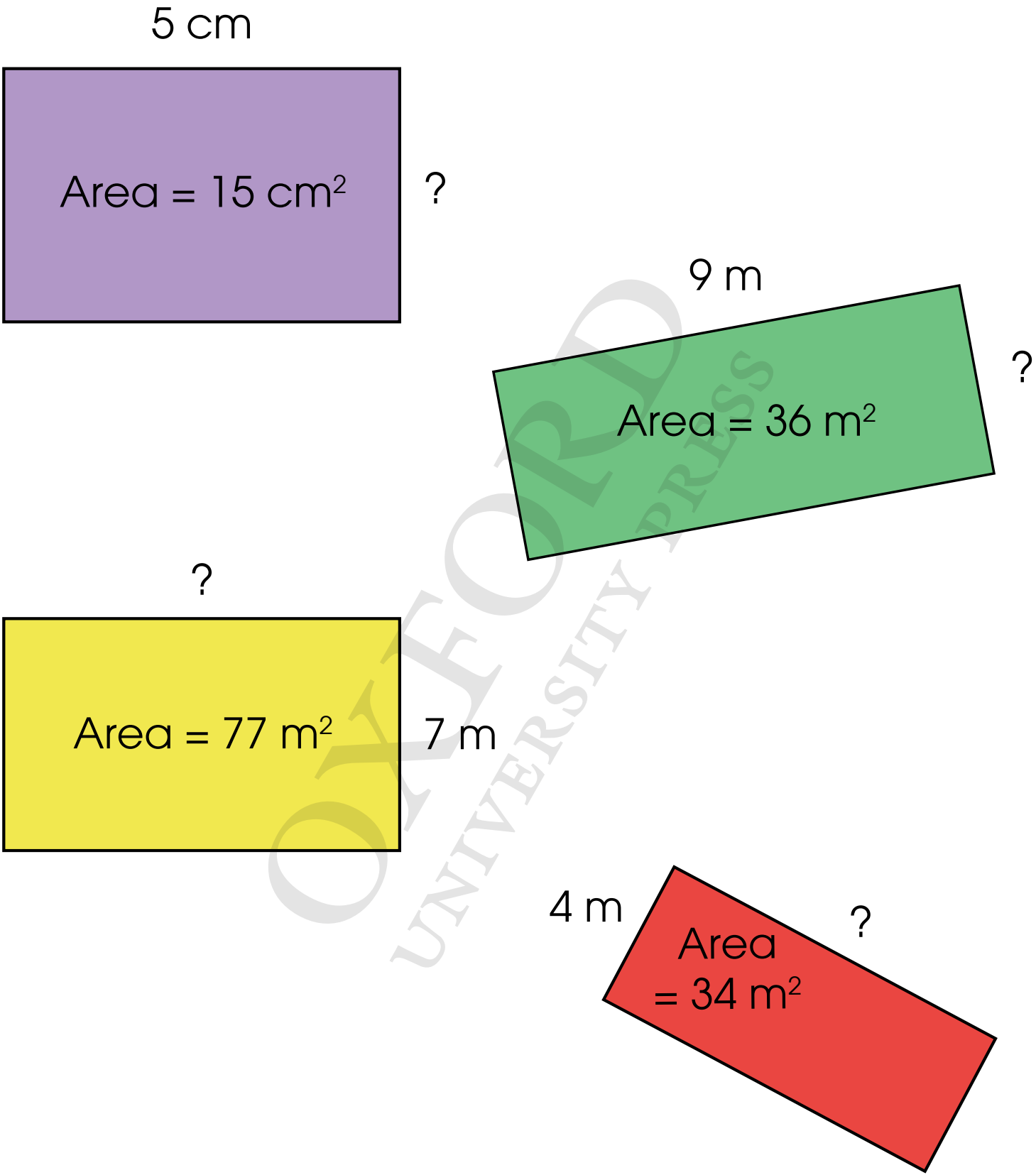

OXFORD UNIVERSITY PRESS

* Note to teacher:

- Cut the shapes out and laminate them to use for Question 1 in 'Practice' (Textbook 4 P224).

Composite Figures

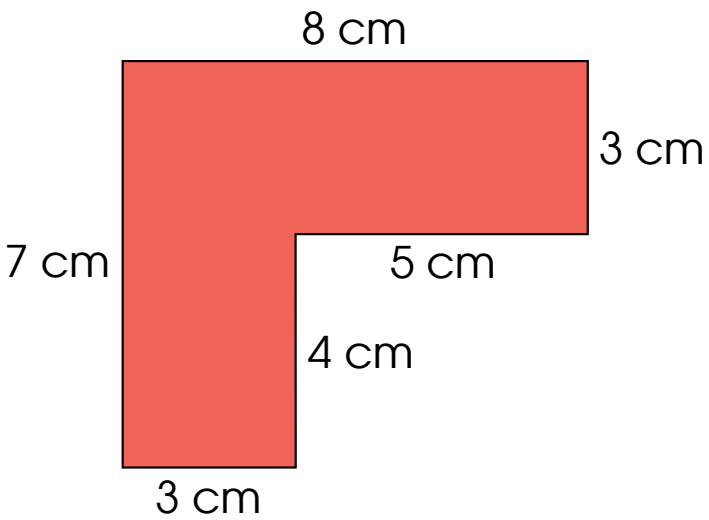

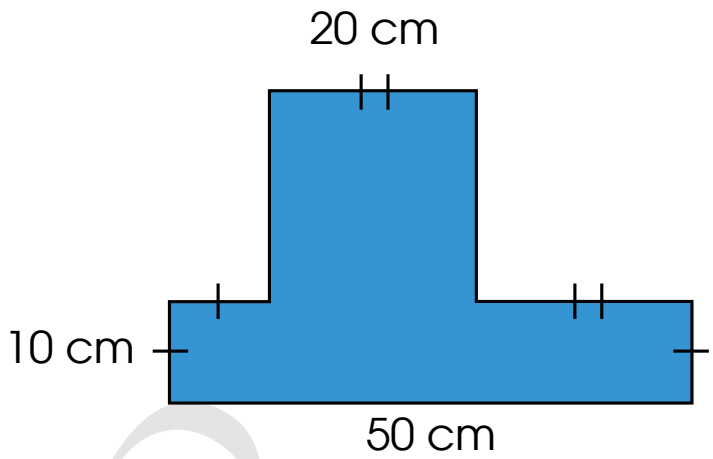

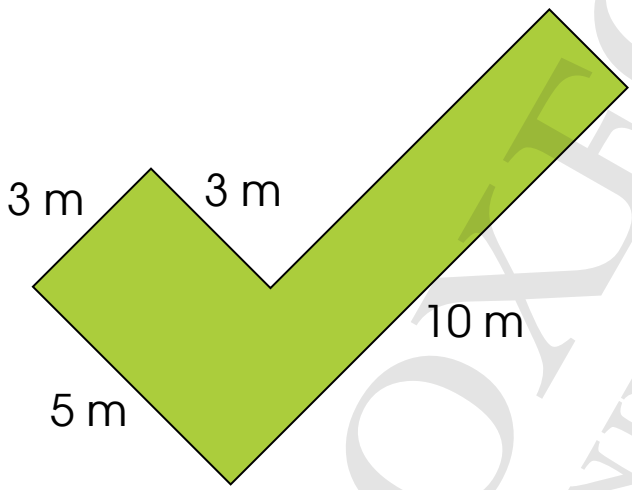

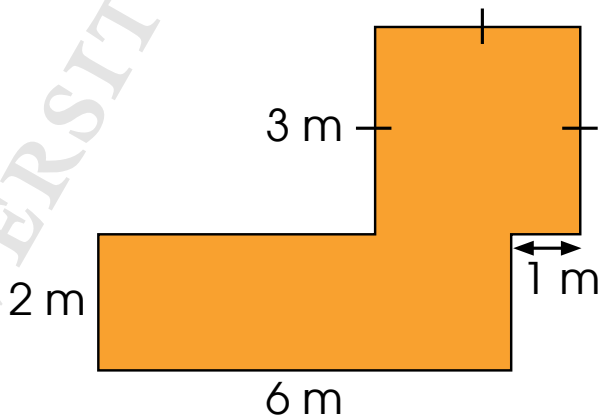

OXFORD UNIVERSITY PRESS

* Note to teacher:

- Cut the shapes out and laminate them to use for the question in 'Practice' (Textbook 4 P230).